Telling the Time in Five-Minute Intervals

I can tell and write the time in 5-minute intervals.

1) Write the time shown underneath each clock.

a)

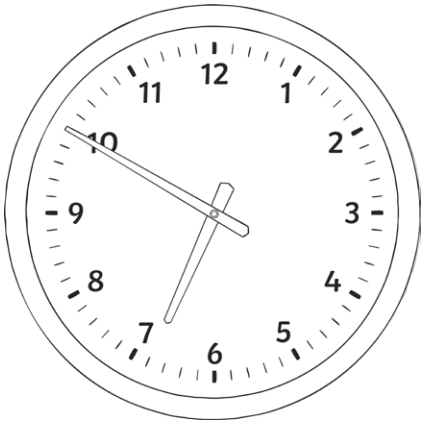

b)

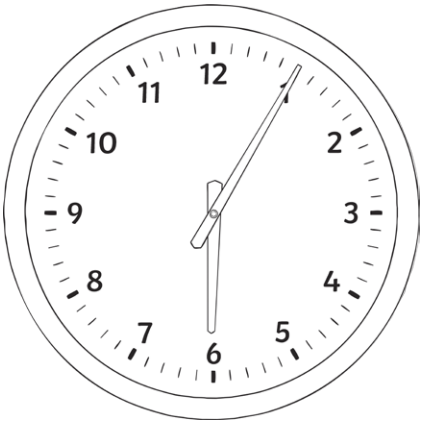

c)

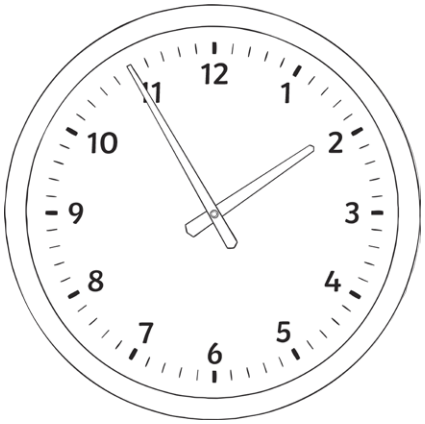

d)

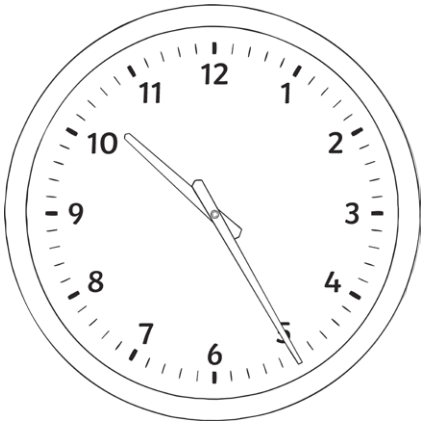

e)

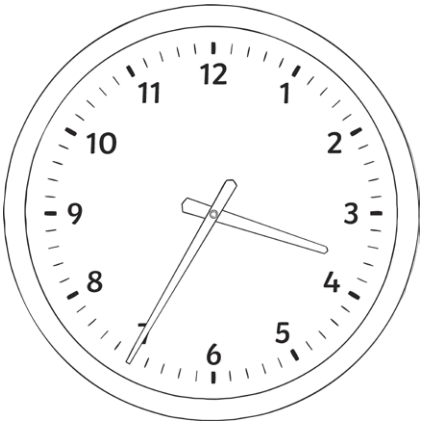

f)

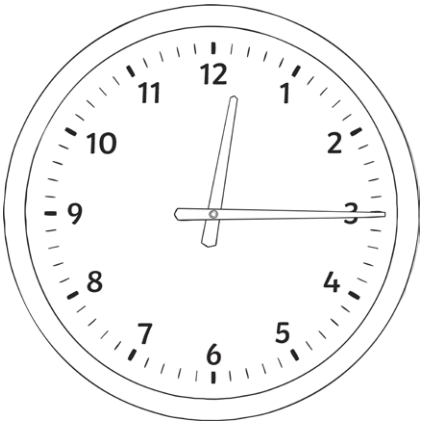

g)

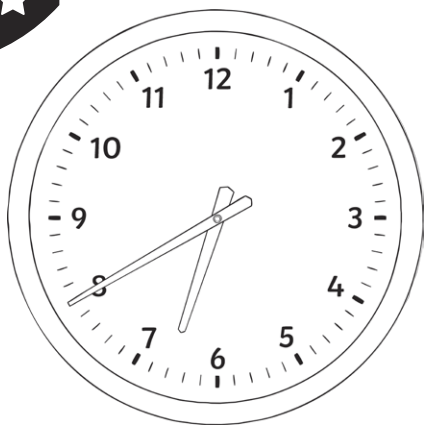

h)

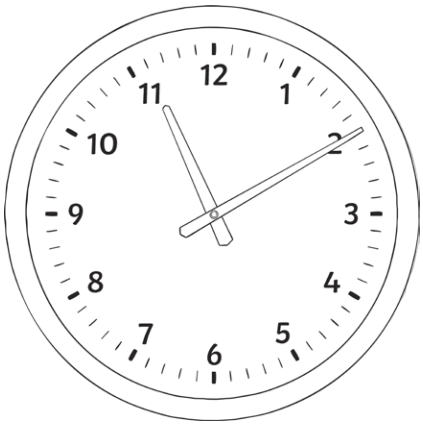

2) Draw hands on each clock to show the time.

a)

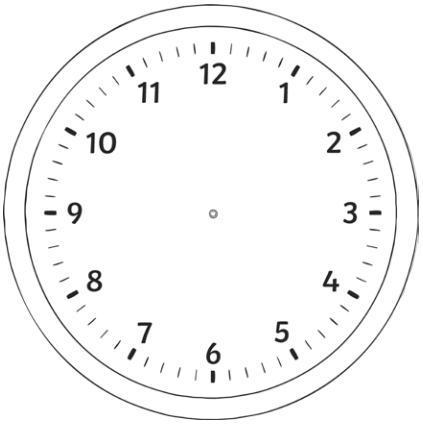

quarter to 3

b)

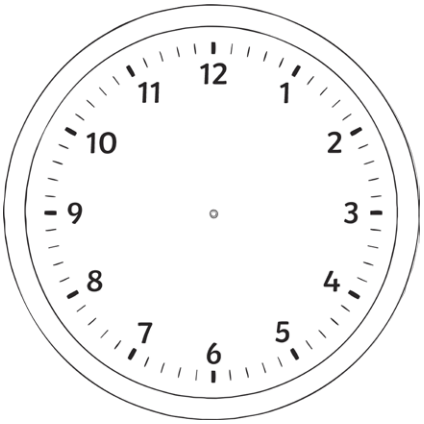

5 past 8

c)

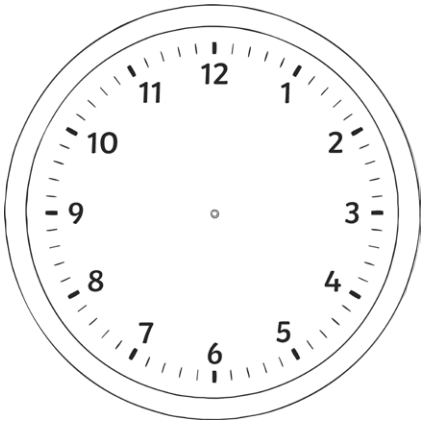

20 past 5

d)

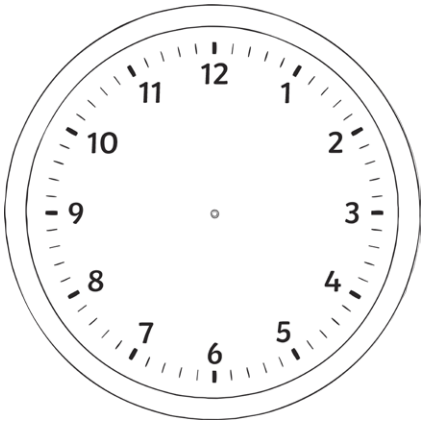

5 to 2

e)

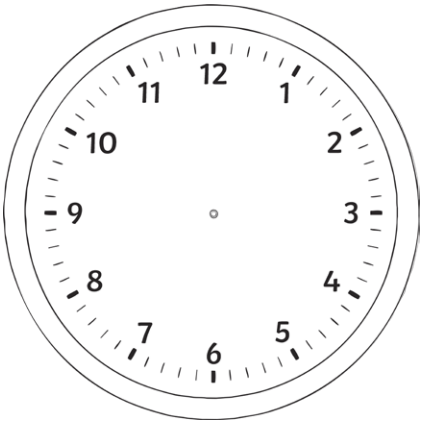

25 past 11

f)

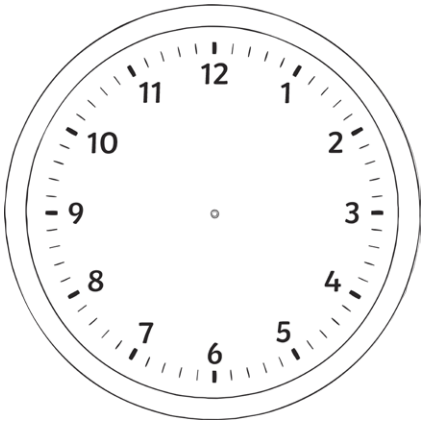

10 to 1

3) Answer each question by drawing hands on the clock and writing the time underneath.

a)

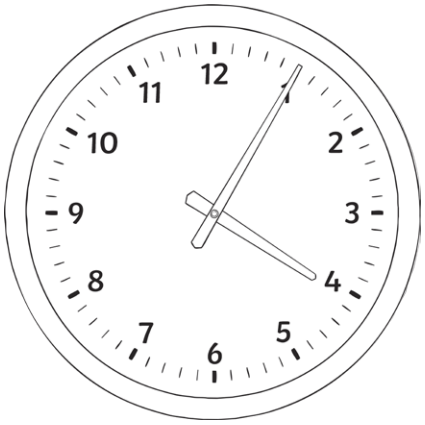

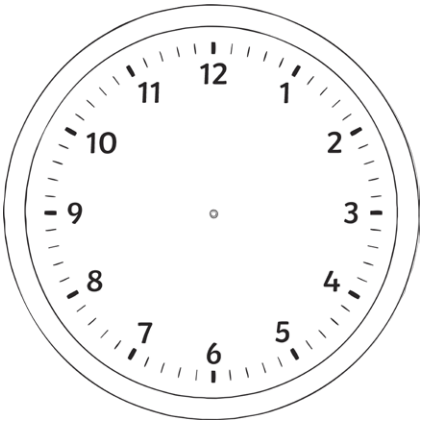

This is the time now:

What time will it be in 5 minutes?

_____

b)

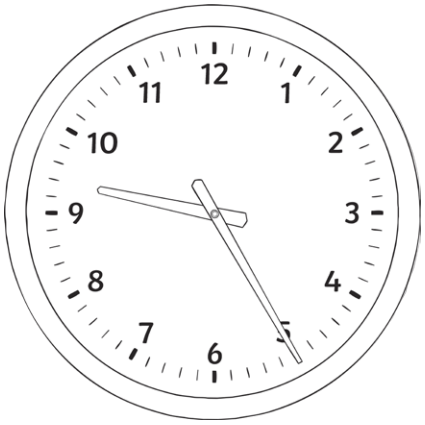

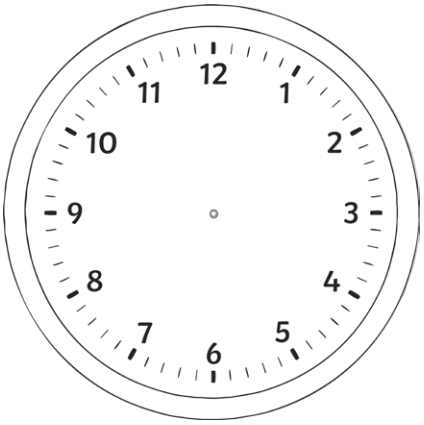

This is the time now:

What time will it be in 20 minutes?

_____

Telling the Time in Five-Minute Intervals **Answers**

Question	Answer
1.	Write the time shown underneath each clock.
a.	10 to 7
b.	5 past 6
c.	5 to 2
d.	25 past 10
e.	25 to 4
f.	quarter past 12
g.	20 to 7
h.	10 past 11
2	Draw hands on each clock to show the time.

a.

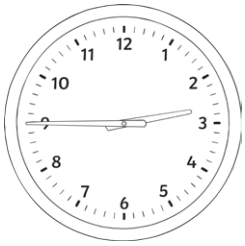

b.

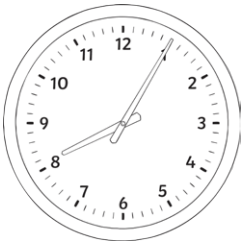

c.

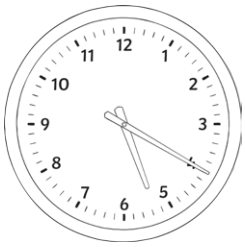

d.

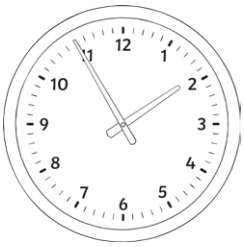

e.

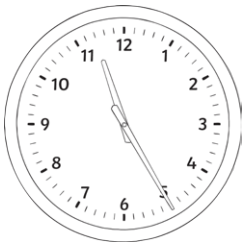

f.

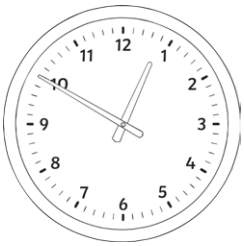

Telling the Time in Five-Minute Intervals **Answers**

Question	Answer	
3.	Answer each question by drawing hands on the clock and writing the time underneath.	
a. 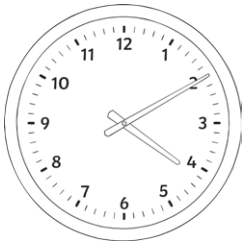 *10 past 4*		b. 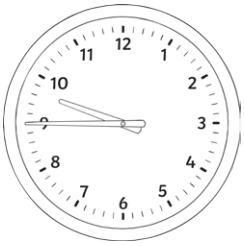 *quarter to 10*