Let’s count in multiples!

Today we will be:

Completing missing number sentences.

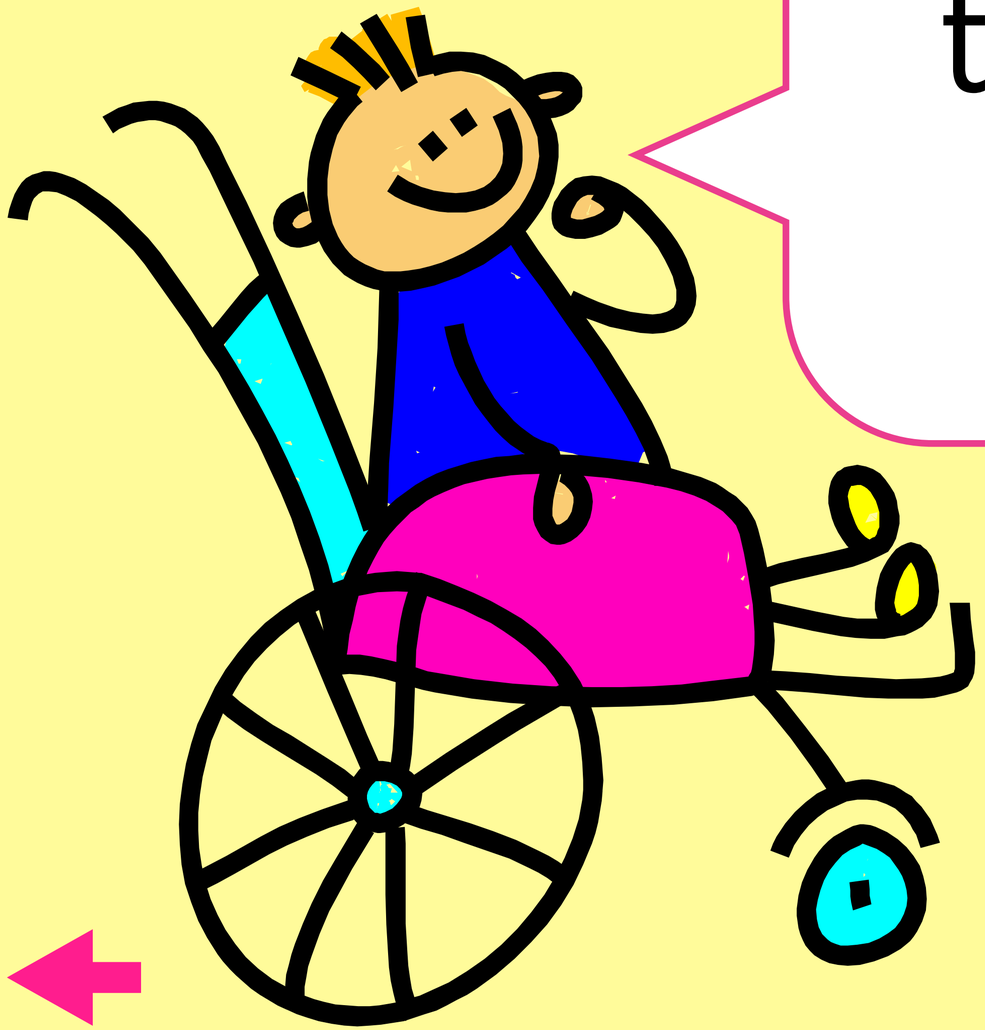

Count in ones to twenty and back to zero.

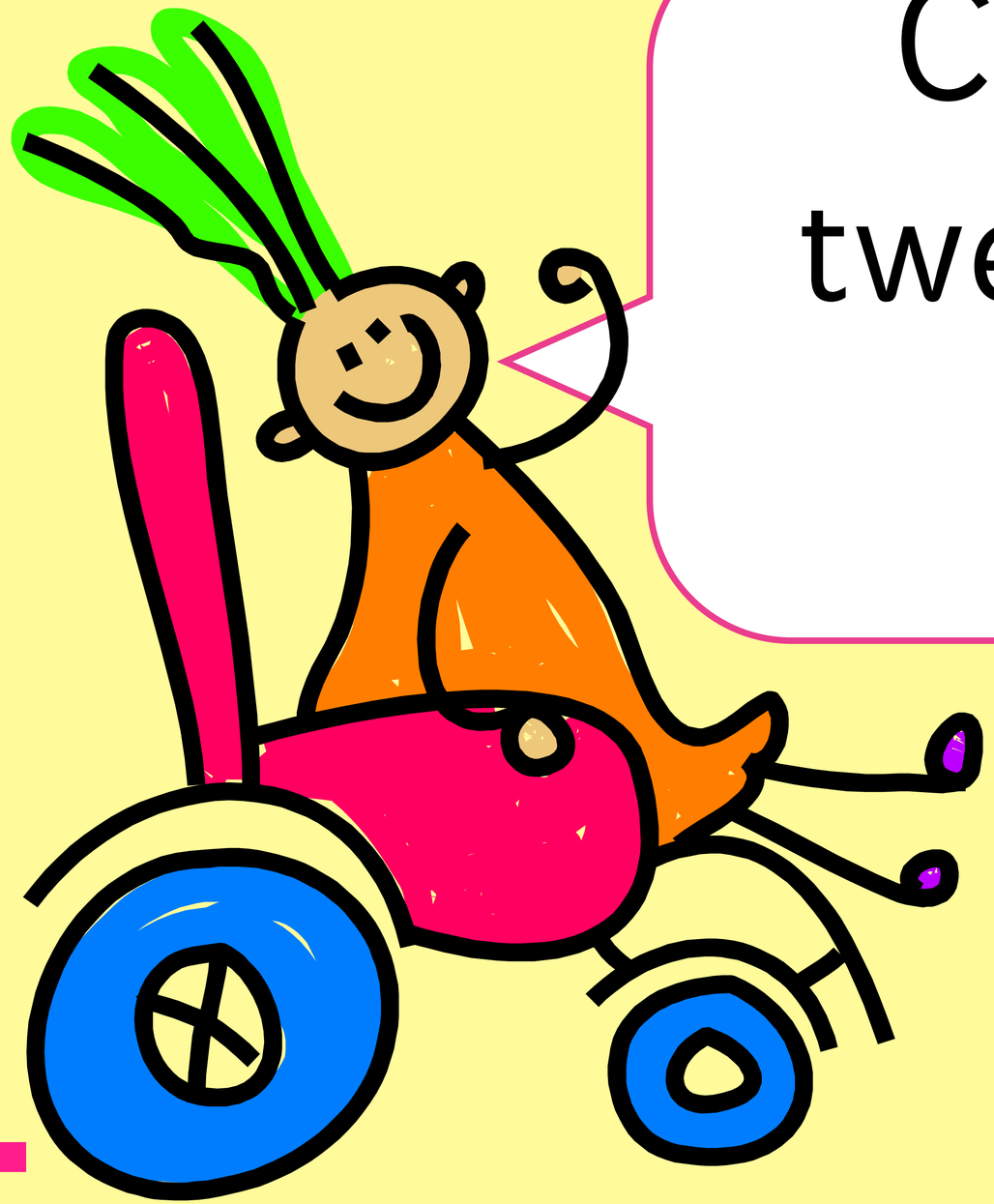

Count in twos to twenty and back to zero.

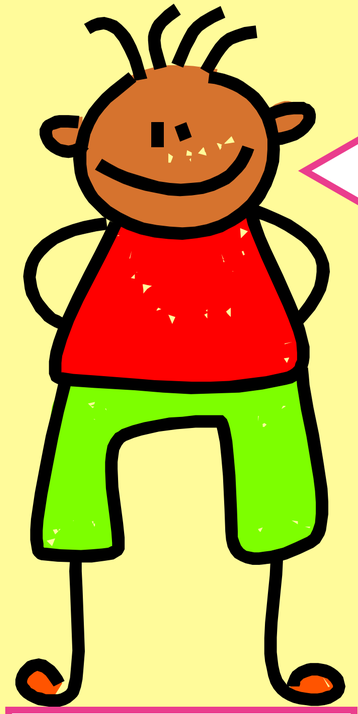

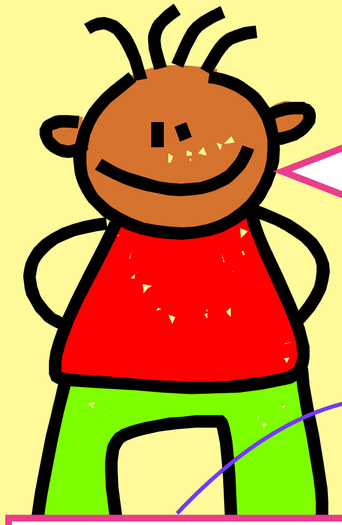

Look at this number sequence. What are the numbers increasing by?

6	8	10	12	14	16

They are increasing in jumps of two.

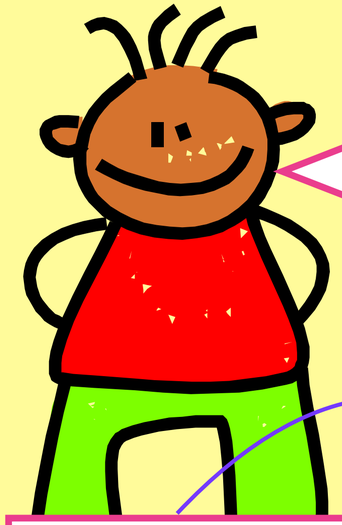

What will the next three numbers be?

+2 +2 +2 +2 +2

6	8	10	12	14	16

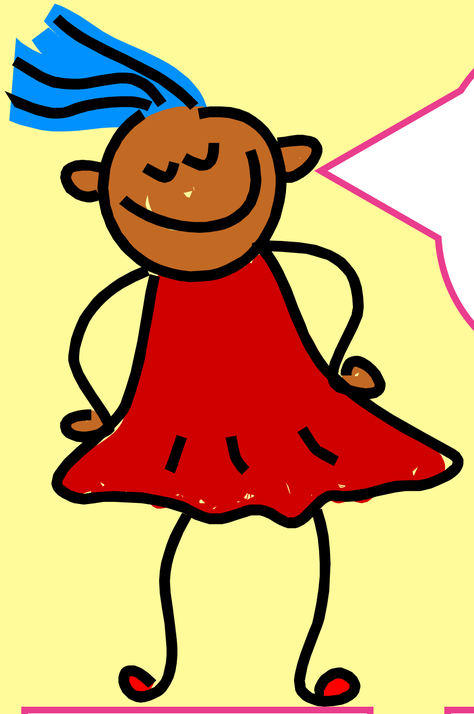

Did you work out the next three numbers in the sequence?

+2 +2 +2 +2 +2

6 8 10 12 14 16

18 20 22

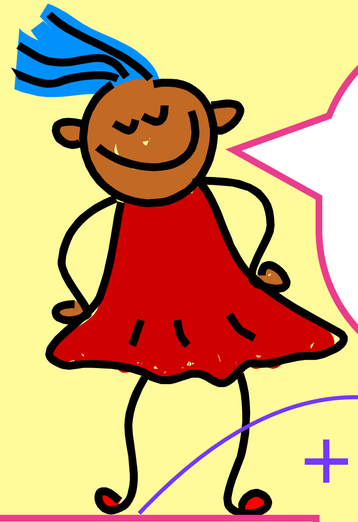

Look at this number sequence. What are the numbers increasing by?

39	40	41	42	43	44

They are increasing in jumps of one.

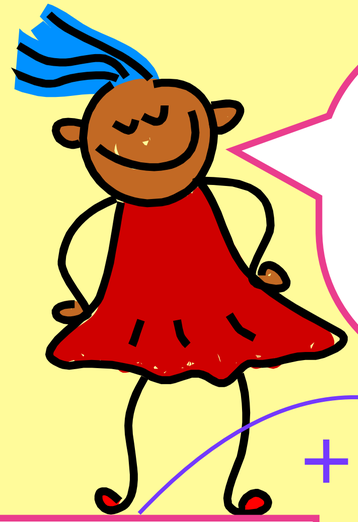

What will the next three numbers be?

+1 +1 +1 +1 +1

39	40	41	42	43	44

Did you work out the next three numbers in the sequence?

+1 +1 +1 +1 +1

39 40 41 42 43 44

45 46 47

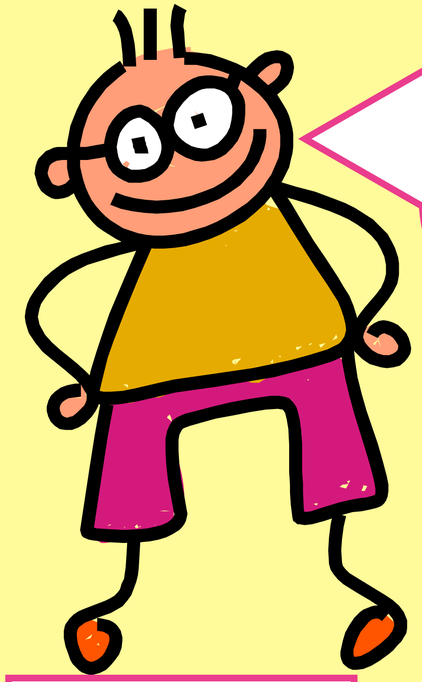

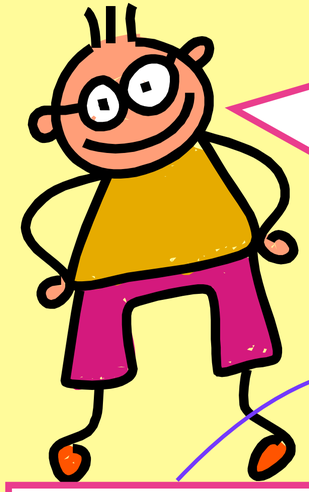

Look at this number sequence. What are the numbers increasing by?

15	20	25	30	35	40

They are increasing in jumps of five.

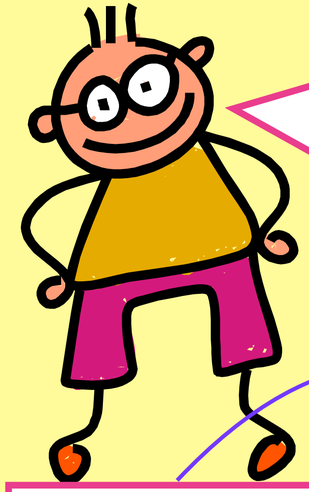

What will the next three numbers be?

+5 +5 +5 +5 +5

15	20	25	30	35	40

Did you work out the next three numbers in the sequence?

+5 +5 +5 +5 +5

15 20 25 30 35 40

45 50 55

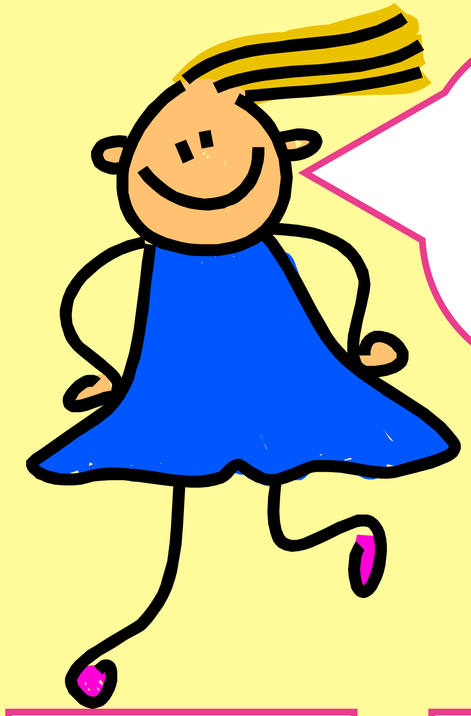

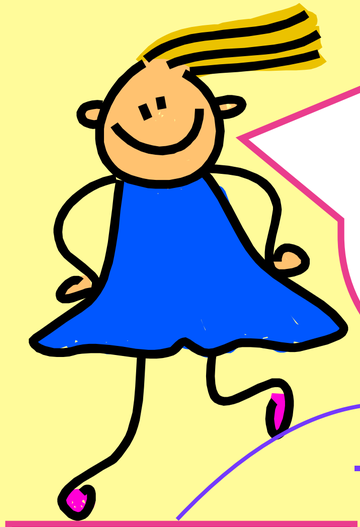

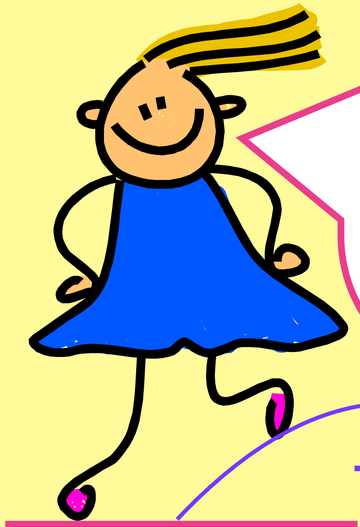

Look at this number sequence. What are the numbers decreasing by?

42	40	38	36	34	32

They are decreasing in jumps of two.
What will the next three numbers be?

-2 -2 -2 -2 -2

42	40	38	36	34	32

Did you work out the next three numbers in the sequence?

-2 -2 -2 -2 -2

42 40 38 36 34 32

30 28 26

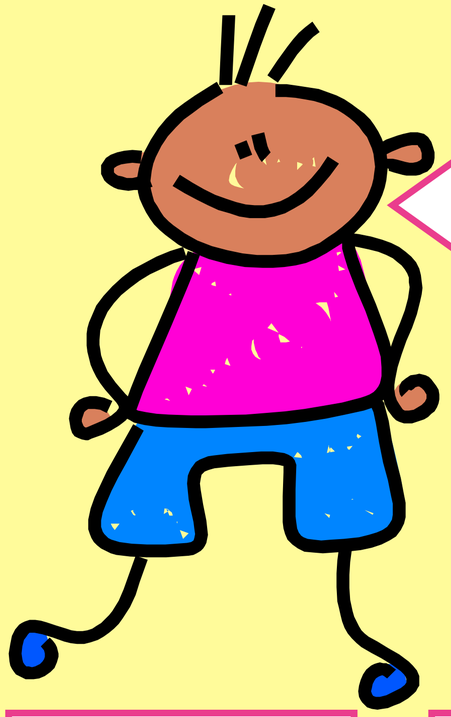

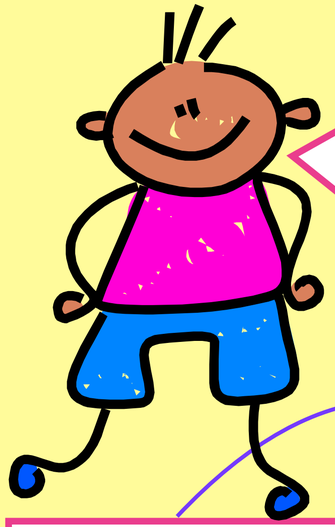

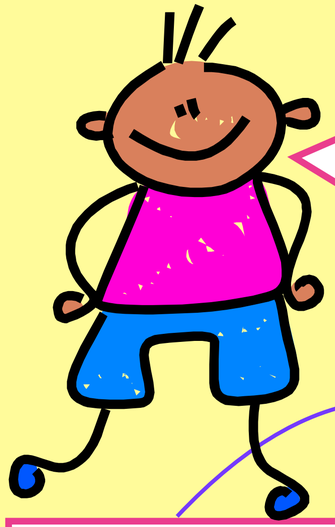

Look at this number sequence. What are the numbers decreasing by?

80	79	78	77	76	75

They are decreasing in jumps of one.
What will the next three numbers be?

-1 -1 -1 -1 -1

80	79	78	77	76	75

Did you work out the next three numbers in the sequence?

-1 -1 -1 -1 -1

80 79 78 77 76 75

74 73 72

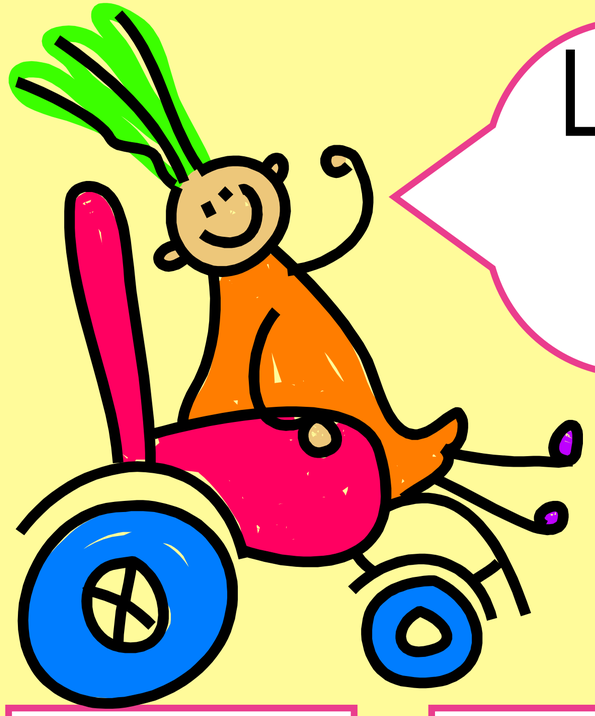

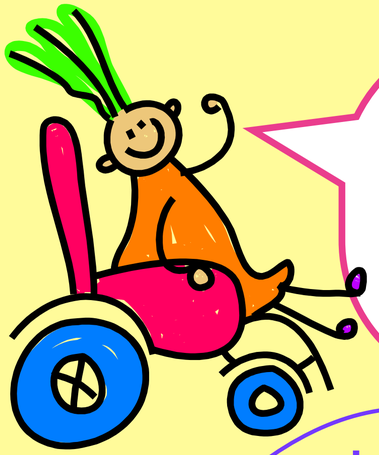

Look at this number sequence. What are the numbers increasing by?

30	40	50	60	70	80

They are increasing in jumps of ten.

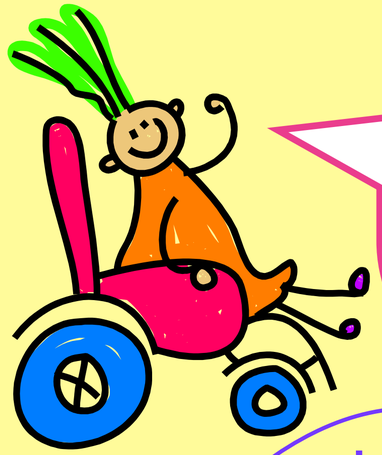

What will the next three numbers be?

+10 +10 +10 +10 +10

30	40	50	60	70	80

Did you work out the next three numbers in the sequence?

+10 +10 +10 +10 +10

30 40 50 60 70 80

90 100 110

Plenary

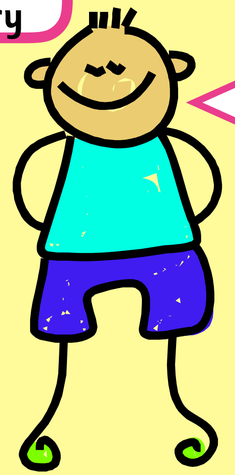

How many numbers in the sequence do you need to be shown before you can correctly guess the next number?

7					

Plenary

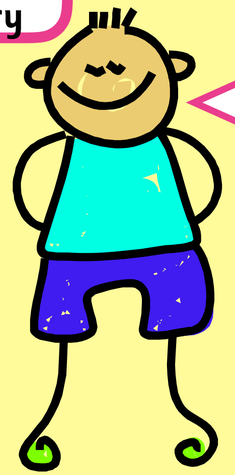

How many numbers in the sequence do you need to be shown before you can correctly guess the next number?

7	9				

Plenary

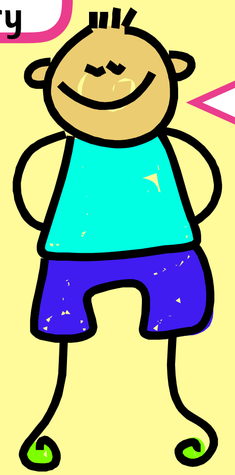

How many numbers in the sequence do you need to be shown before you can correctly guess the next number?

7	9	11			

Plenary

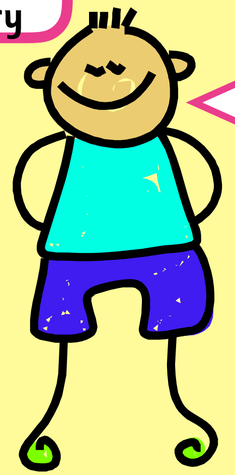

How many numbers in the sequence do you need to be shown before you can correctly guess the next number?

7	9	11	13		

Plenary

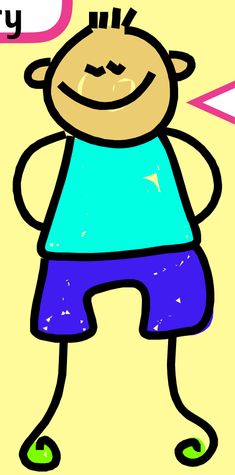

How many numbers in the sequence do you need to be shown before you can correctly guess the next number?

7	9	11	13	15	

Plenary

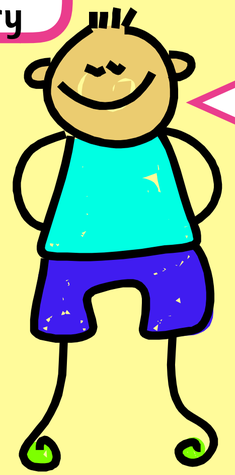

The sequence was increasing in jumps of two.

+2 +2 +2 +2 +2

7	9	11	13	15	17

Plenary

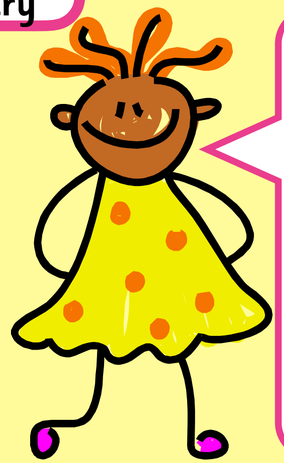

How many numbers in the sequence do you need to be shown before you can correctly guess the next number?

64					

Plenary

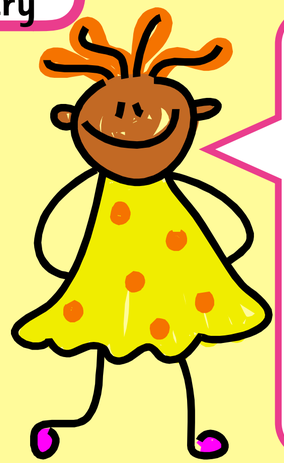

How many numbers in the sequence do you need to be shown before you can correctly guess the next number?

64	54				

Plenary

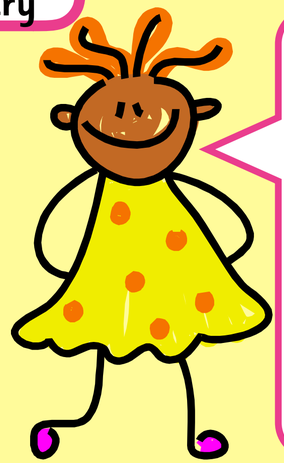

How many numbers in the sequence do you need to be shown before you can correctly guess the next number?

64	54	44			

Plenary

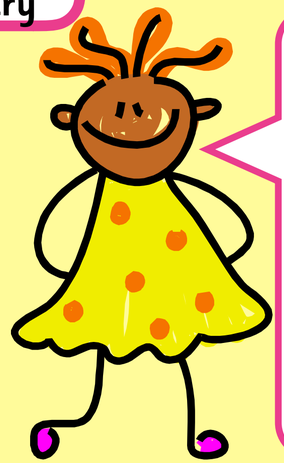

How many numbers in the sequence do you need to be shown before you can correctly guess the next number?

64	54	44	34		

Plenary

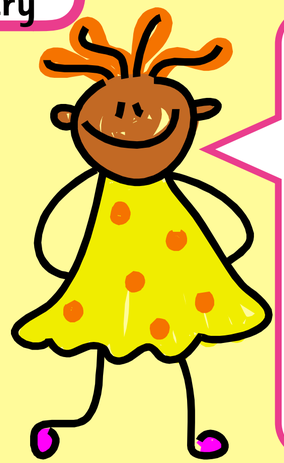

How many numbers in the sequence do you need to be shown before you can correctly guess the next number?

64	54	44	34	24	

Plenary

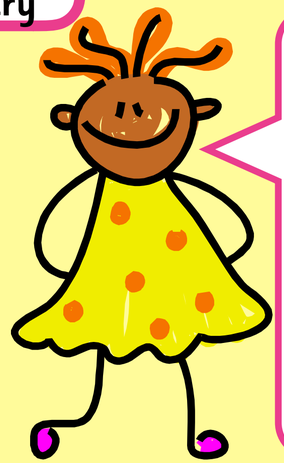

The sequence was decreasing in jumps of ten.

-10 -10 -10 -10 -10

64	54	44	34	24	14

Plenary

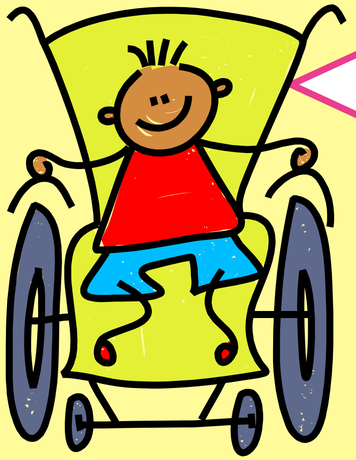

How many numbers in the sequence do you need to be shown before you can correctly guess the next number?

16					

Plenary

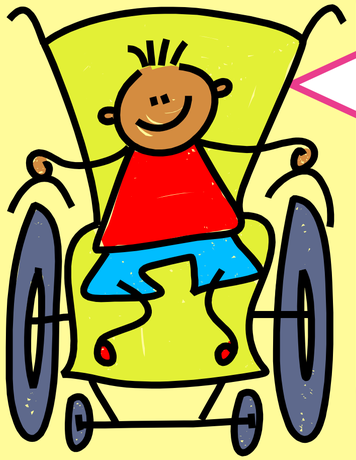

How many numbers in the sequence do you need to be shown before you can correctly guess the next number?

16	21				

Plenary

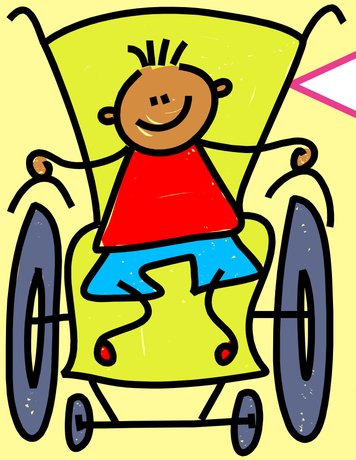

How many numbers in the sequence do you need to be shown before you can correctly guess the next number?

16	21	26			

Plenary

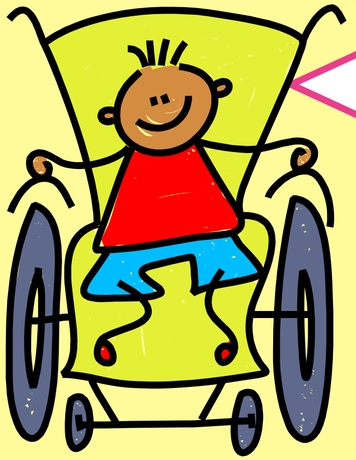

How many numbers in the sequence do you need to be shown before you can correctly guess the next number?

16	21	26	31		

Plenary

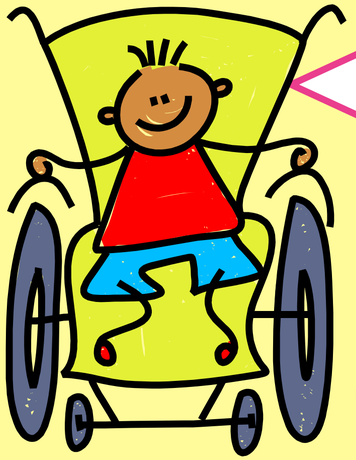

How many numbers in the sequence do you need to be shown before you can correctly guess the next number?

16	21	26	31	36	

Plenary

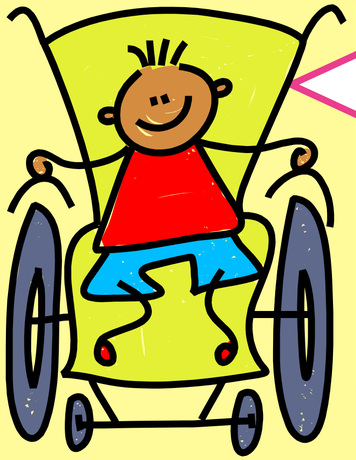

The sequence was increasing in jumps of five.

+5 +5 +5 +5 +5

16	21	26	31	36	41