Double
1
is

Double
2
is

Double
3
is

Double
4
is

Double
5
is

Double
6
is

Double
7
is

Double
8
is

Double
9
is

Double
10
is

Double
is

Double
is

Copyright © PlanBee Resources Ltd 2017

Let's use number facts! Worksheet 1A

Name: _____ **Date:** _____

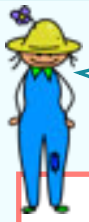

Use blocks and mirrors to work out these doubles!

Double one	1+1=
Double six	6+6=
Double three	3+3=
Double ten	10+10=
Double eight	8+8=
Double seven	7+7=
Double two	2+2=
Double five	5+5=
Double nine	9+9=
Double four	4+4=

Copyright © PlanBee Resources Ltd 2017

Let's use number facts! Worksheet 1B

Name: _____ **Date:** _____

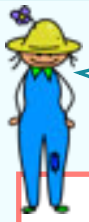

Use blocks to work out these doubles!
Write what you have done as a number sentence.

Double one	1+1=
Double six	
Double three	
Double ten	
Double eight	
Double seven	
Double two	
Double five	
Double nine	
Double four	

Copyright © PlanBee Resources Ltd 2017

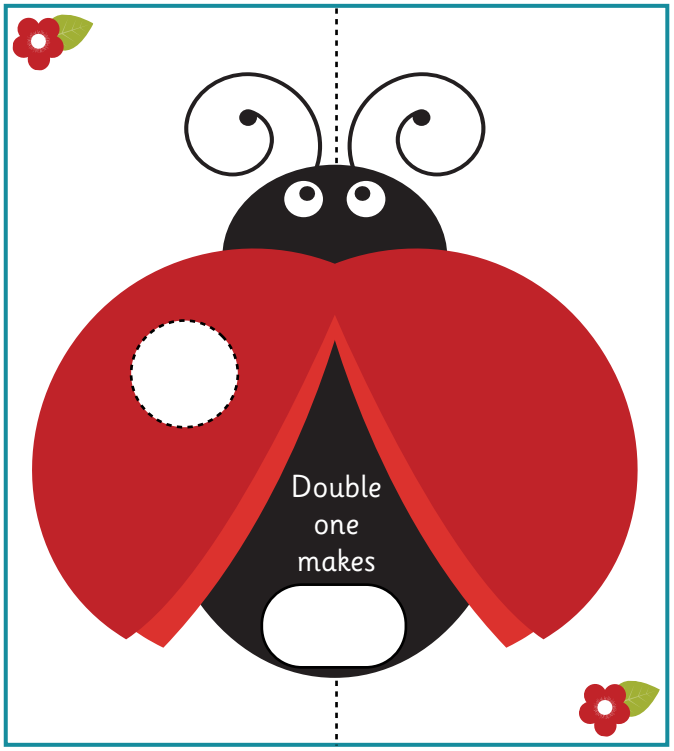

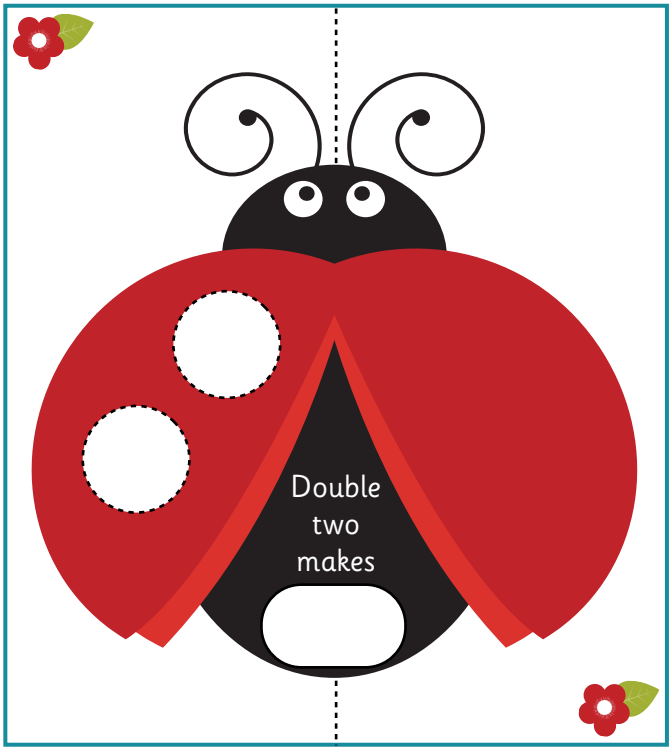

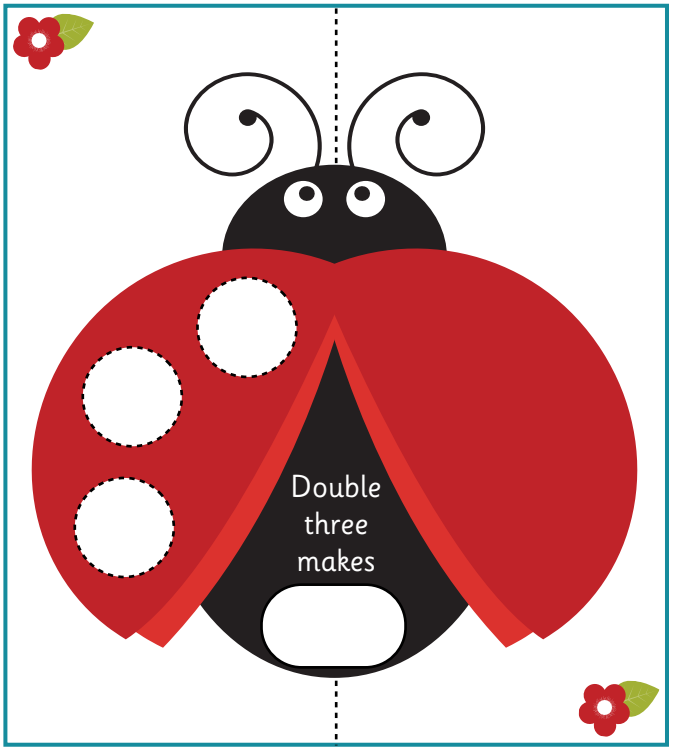

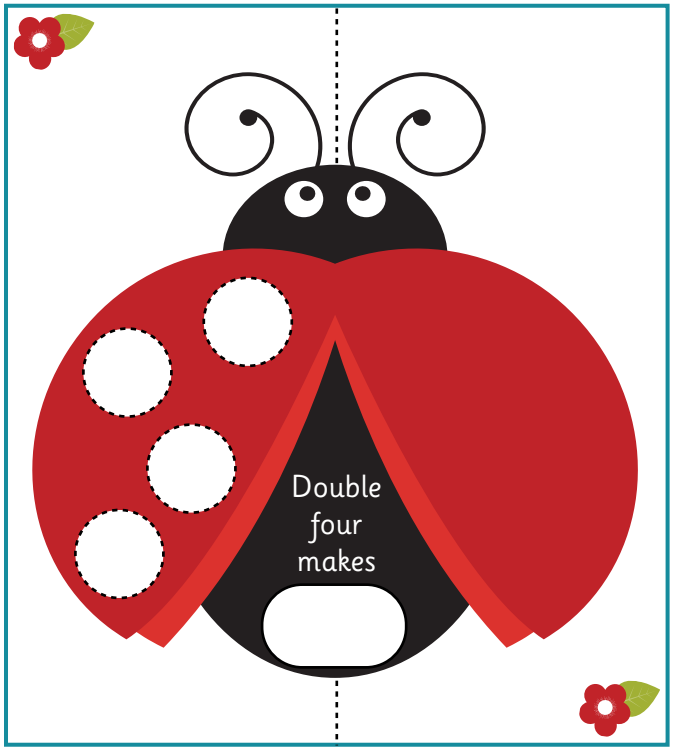

Paint the spots on the ladybird then fold it in half to find the double.

Copyright © PlanBee Resources Ltd 2017

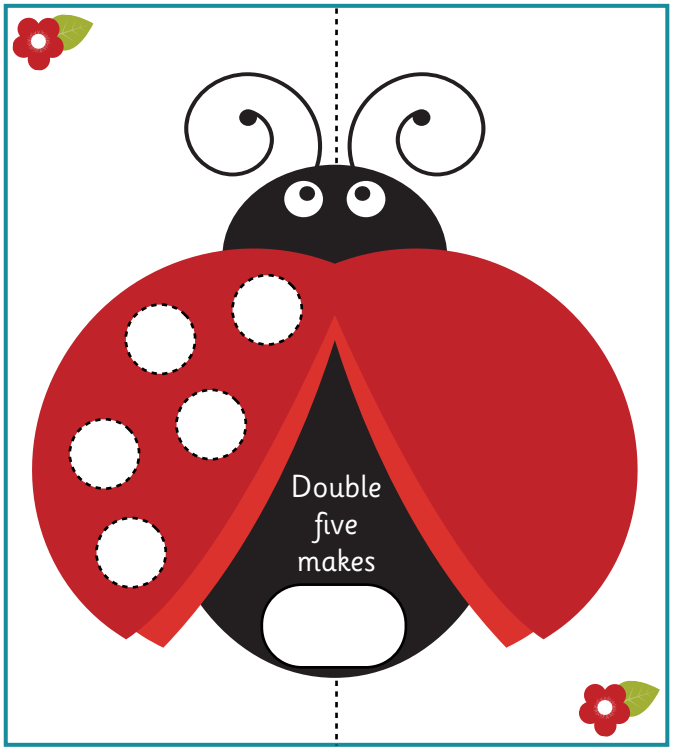

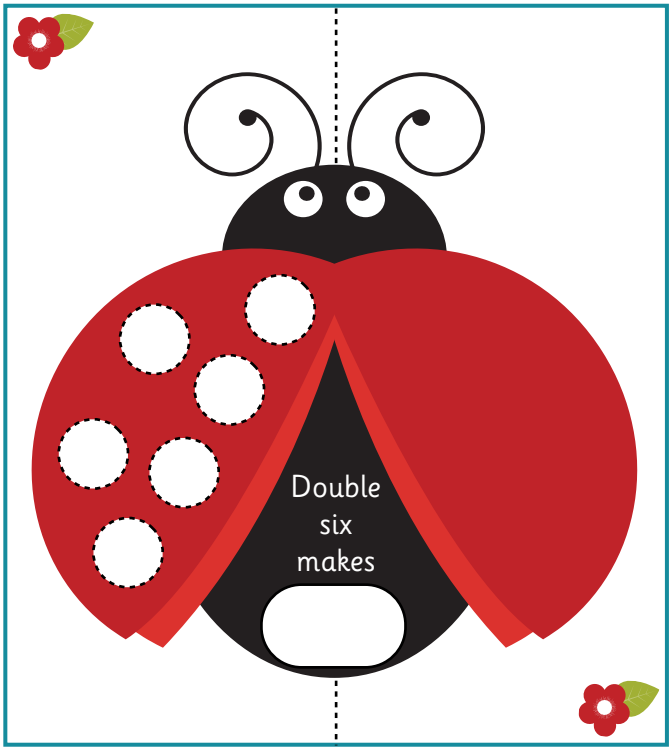

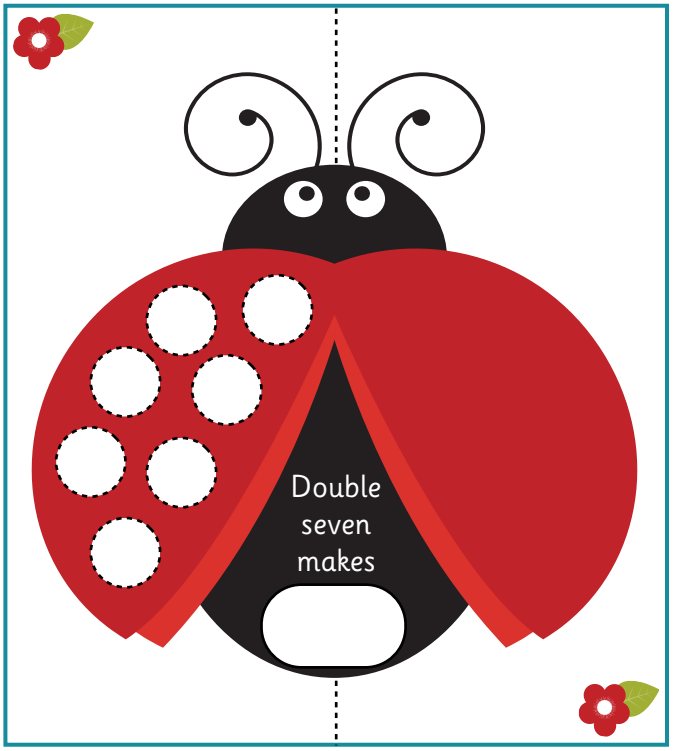

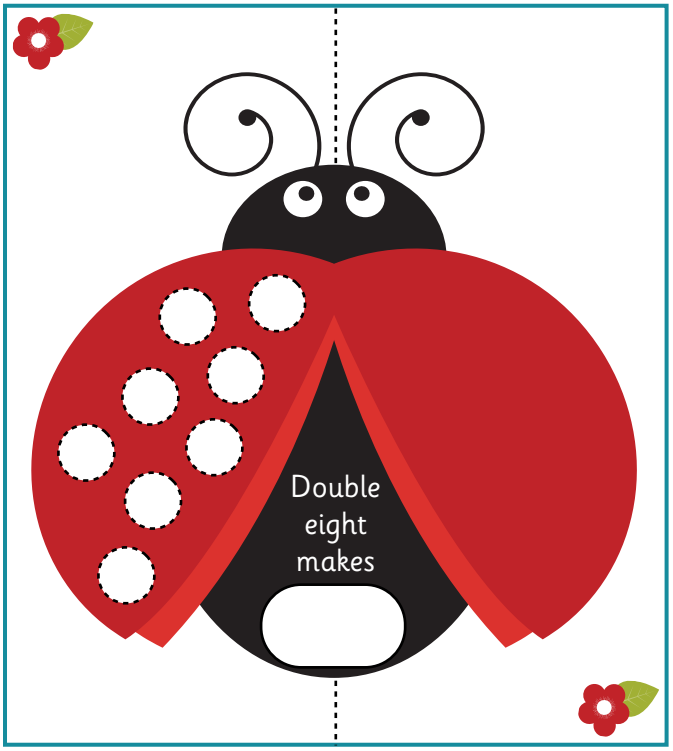

Paint the spots on the ladybird then fold it in half to find the double.

Copyright © PlanBee Resources Ltd 2017

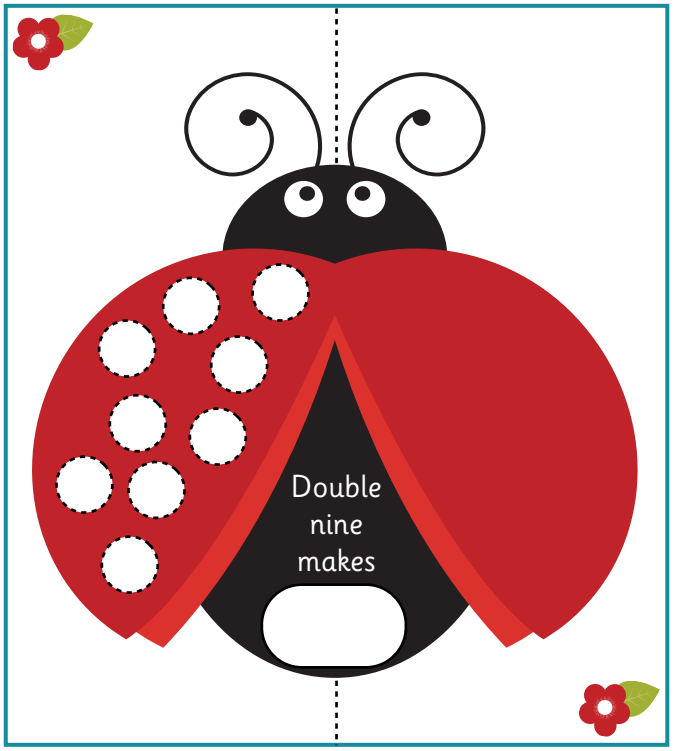

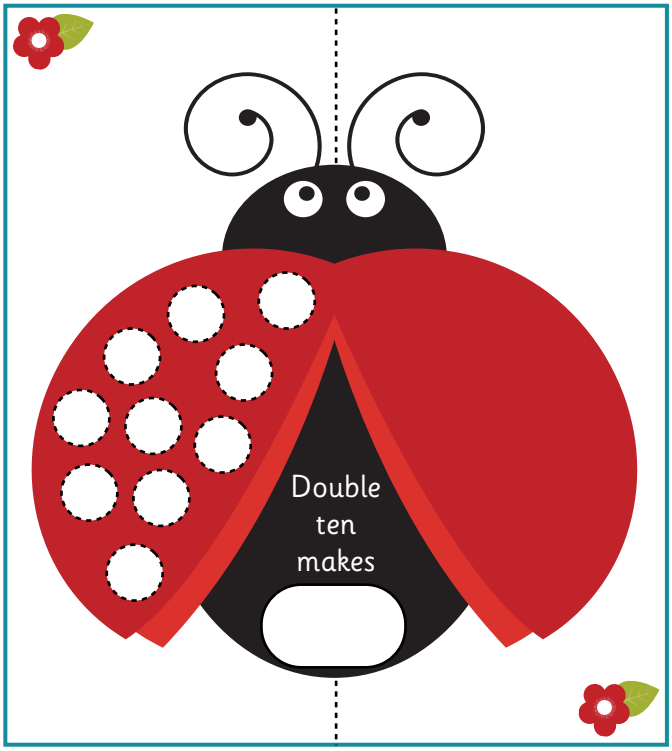

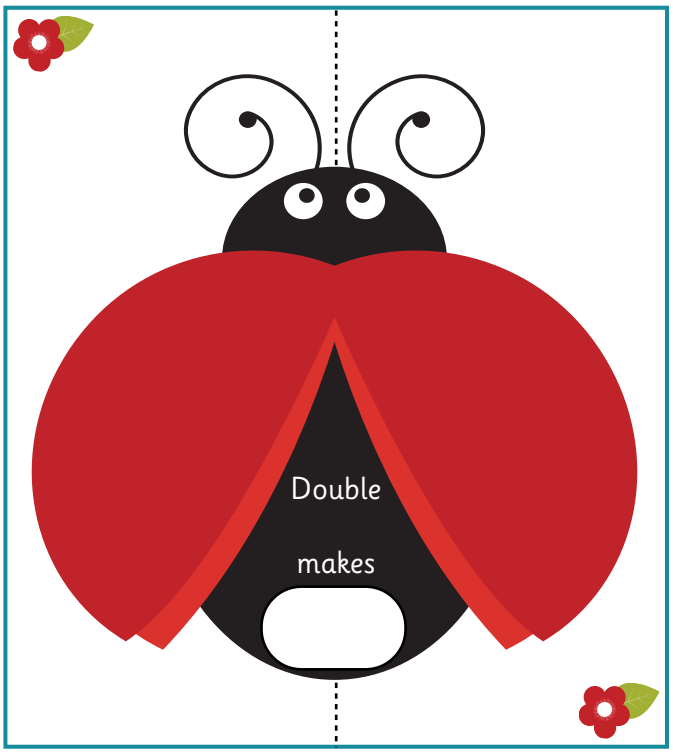

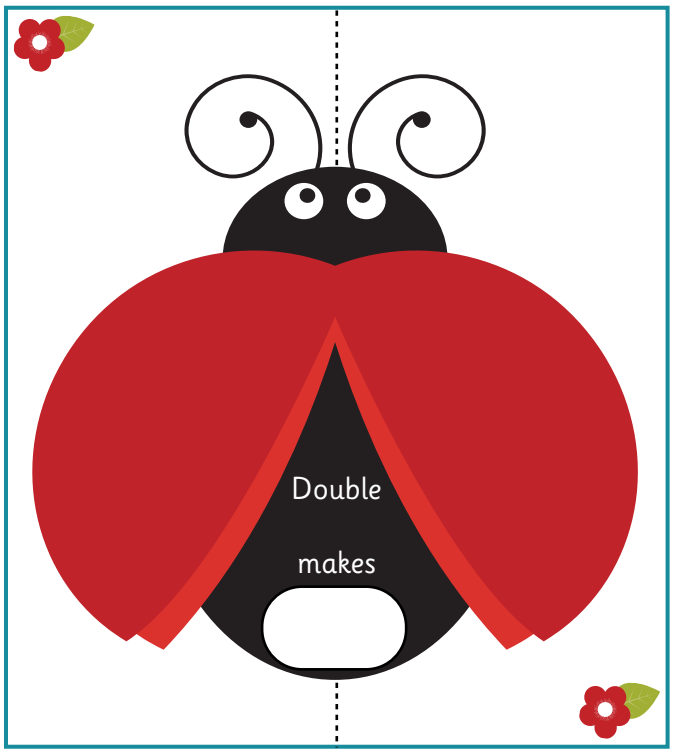

Paint the spots on the ladybird then fold it in half to find the double.

Copyright © PlanBee Resources Ltd 2017

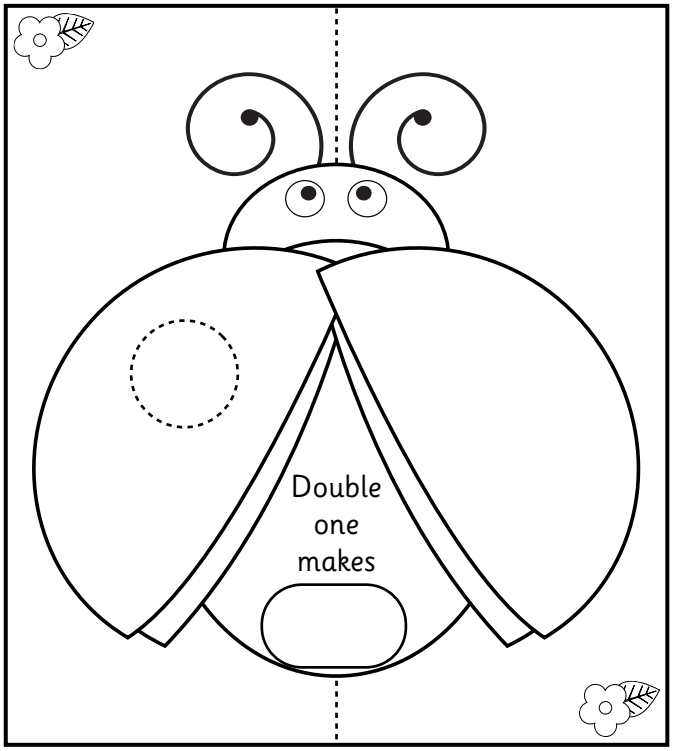

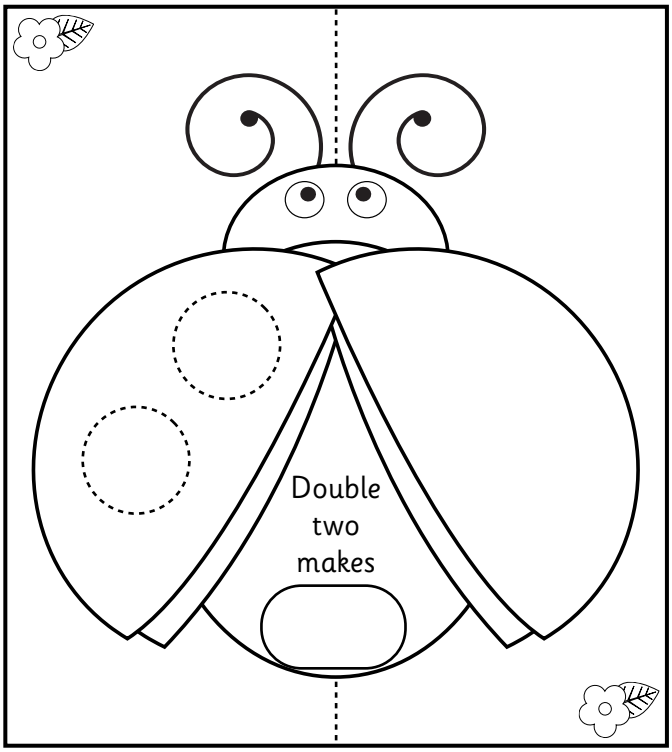

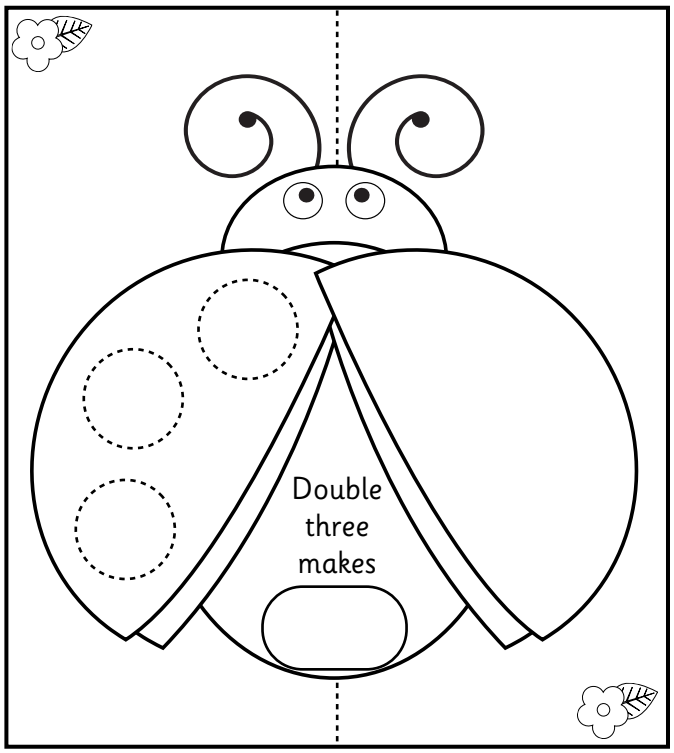

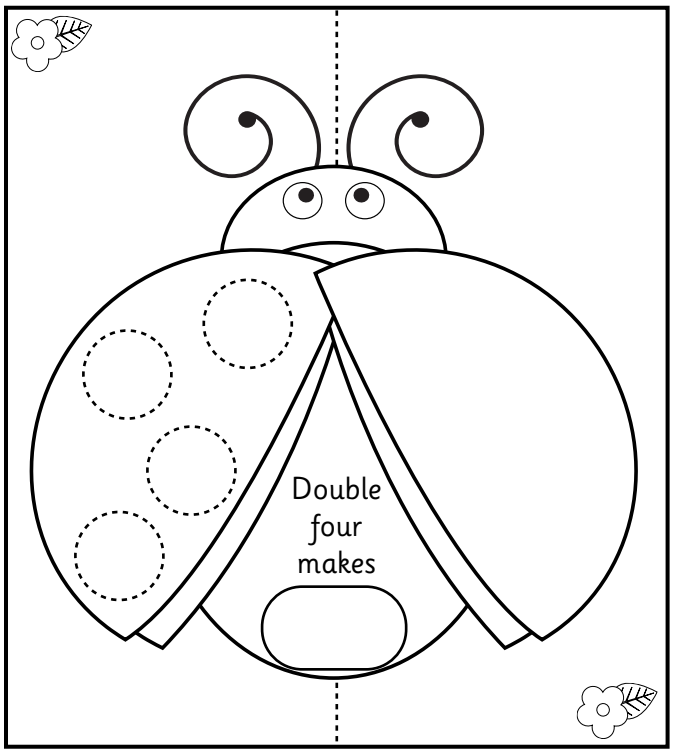

Paint the spots on the ladybird then fold it in half to find the double.

Copyright © PlanBee Resources Ltd 2017

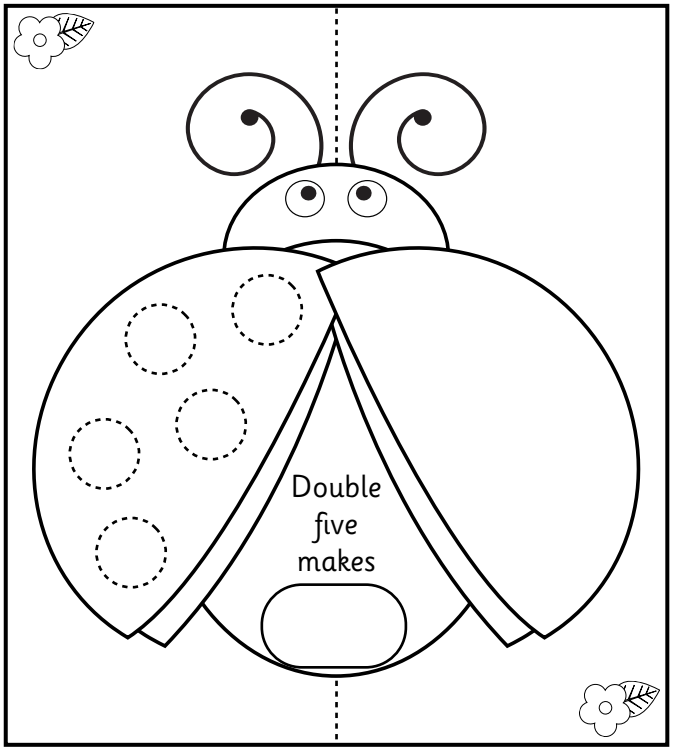

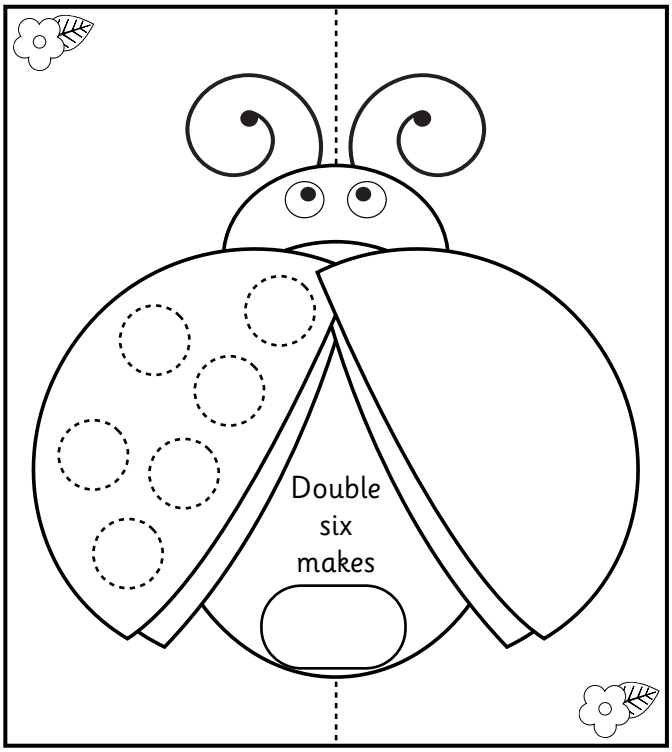

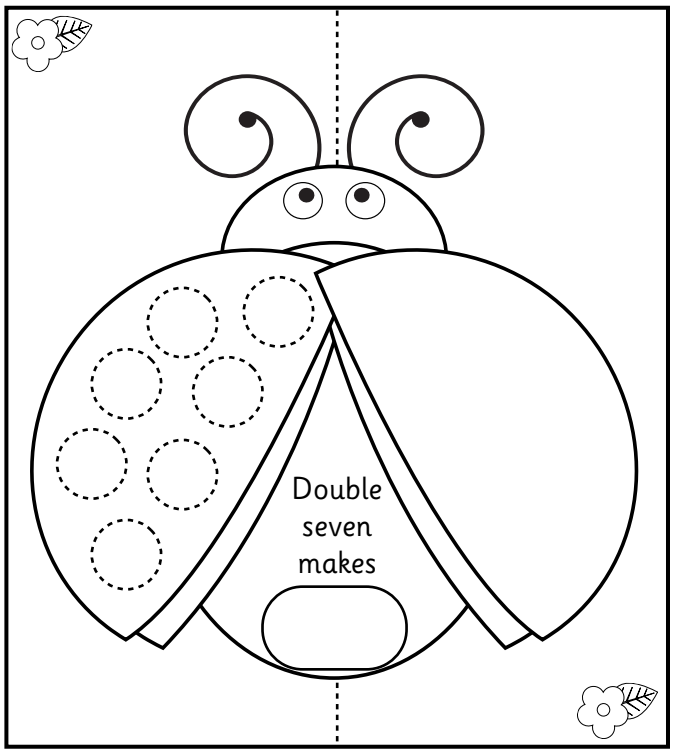

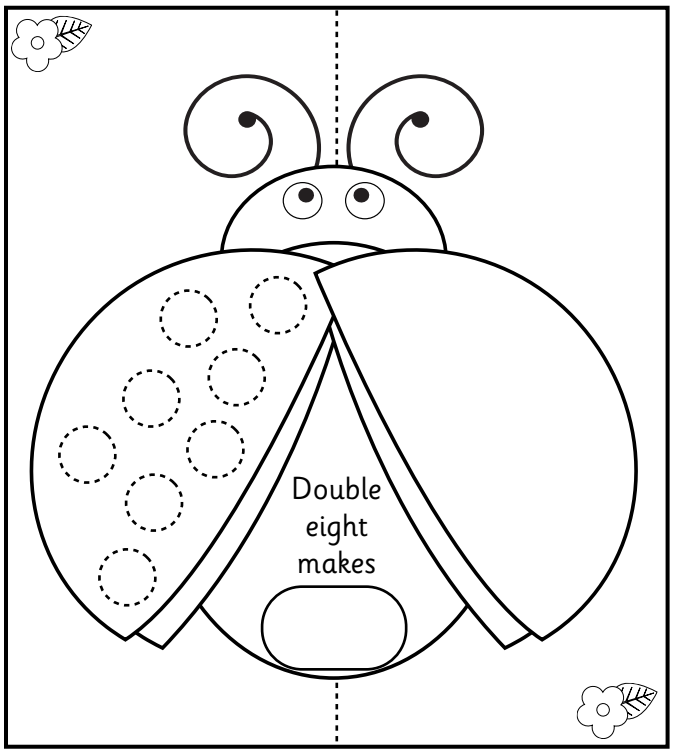

Paint the spots on the ladybird then fold it in half to find the double.

Copyright © PlanBee Resources Ltd 2017

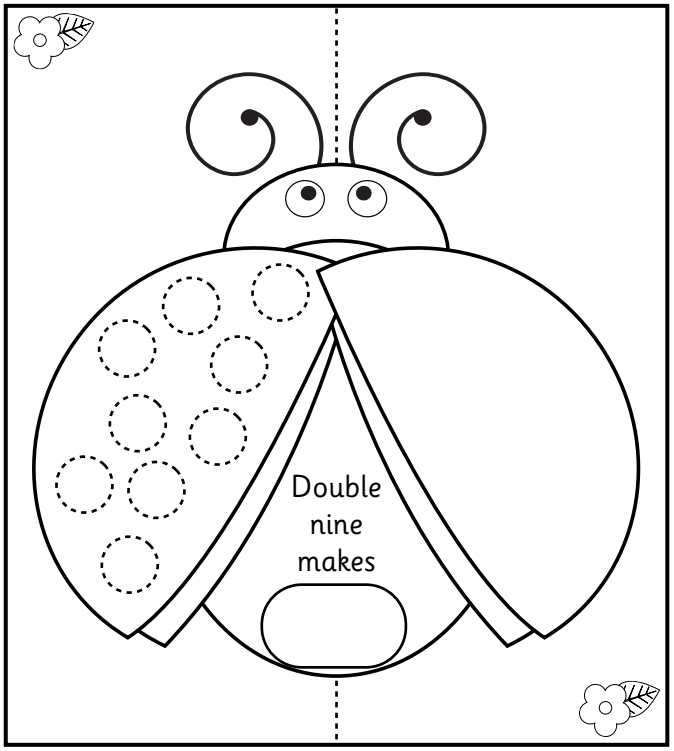

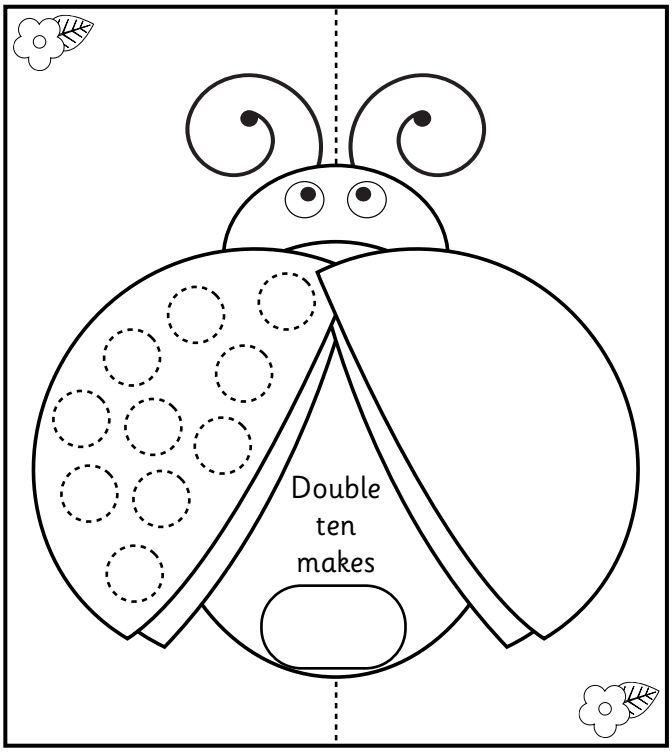

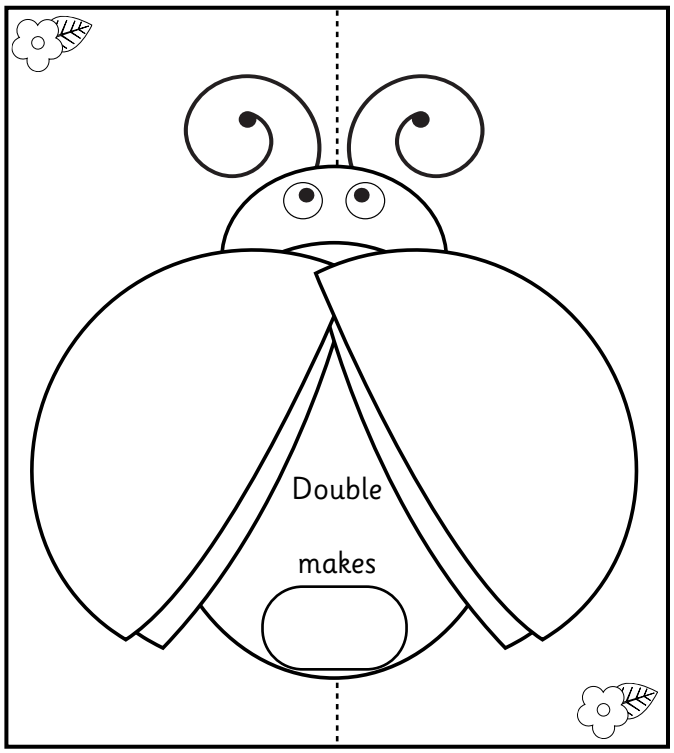

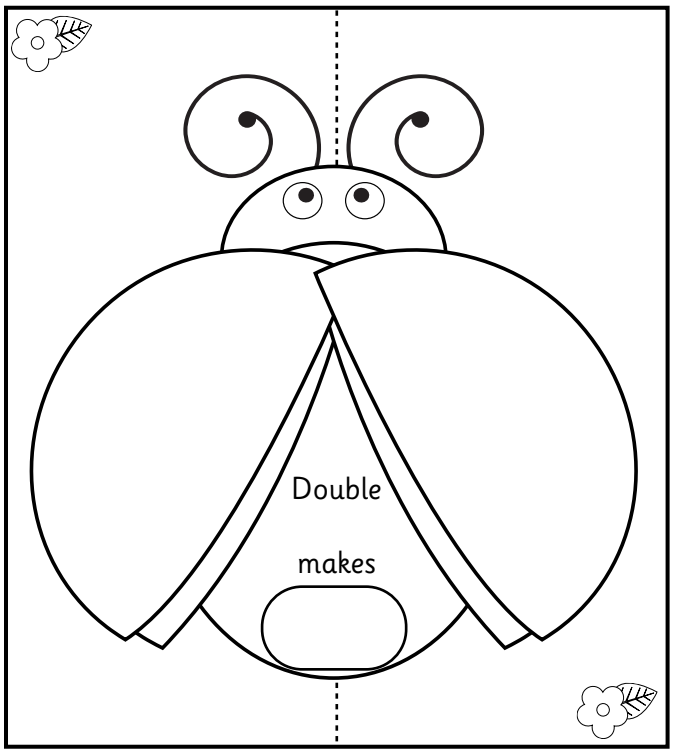

Paint the spots on the ladybird then fold it in half to find the double.

Copyright © PlanBee Resources Ltd 2017

Let's use number facts! Photo Sheet

Name: _____ **Date:** _____

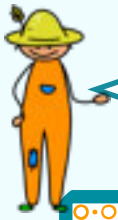

Today I have been using and learning doubles number facts.

Stick your photo here

Which resources did you use?

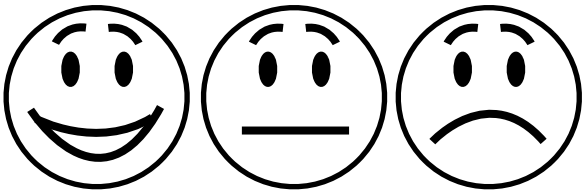

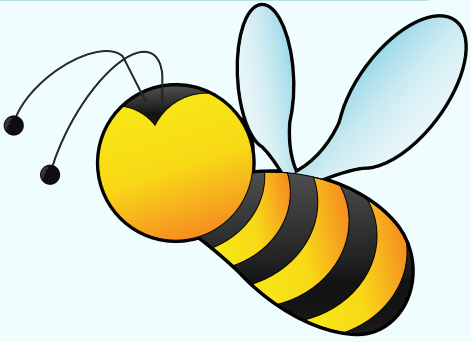

Draw the face on the bee to self-assess your work.

Copyright © PlanBee Resources Ltd 2017